UŽRAŠYK TEISINGAS SUDĖTIES LYGTIS IR APSKAIČIUOK!

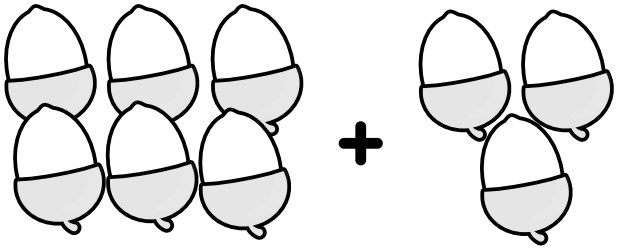

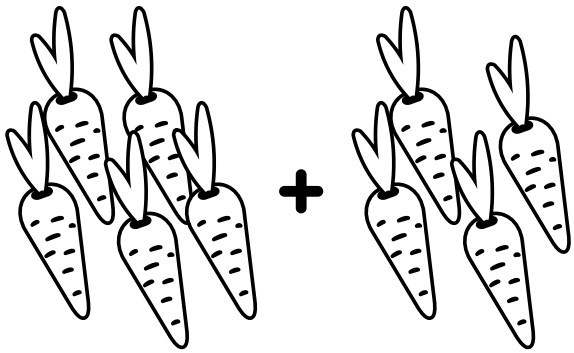

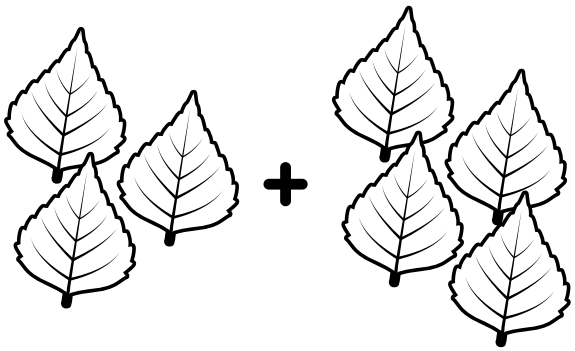

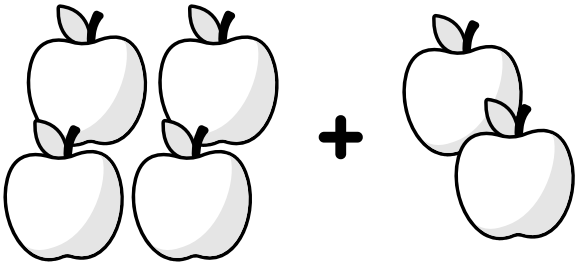

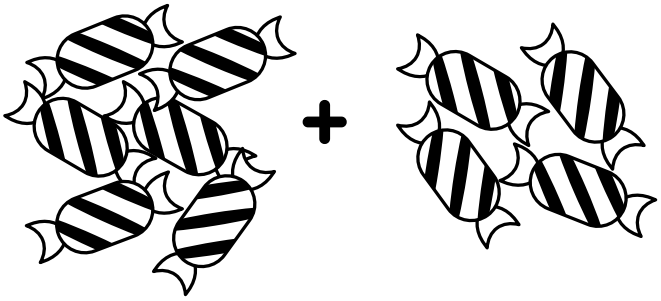

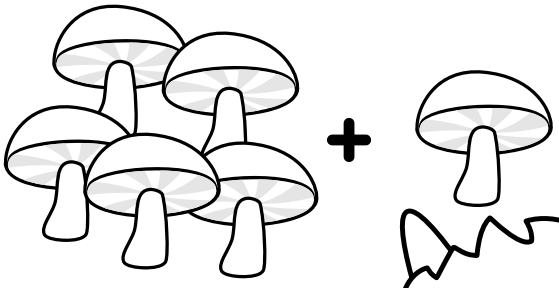

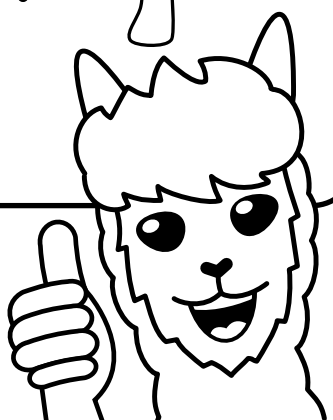

UŽRAŠYK TEISINGAS ATIMTIES LYGTIS IR APSKAIČIUOK!

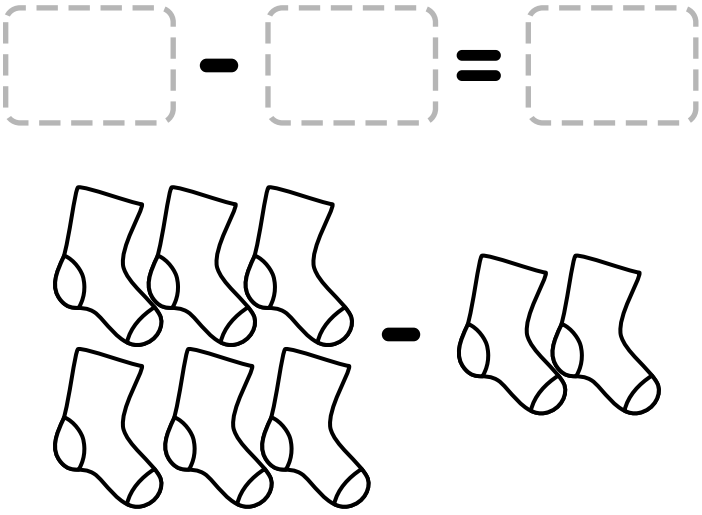

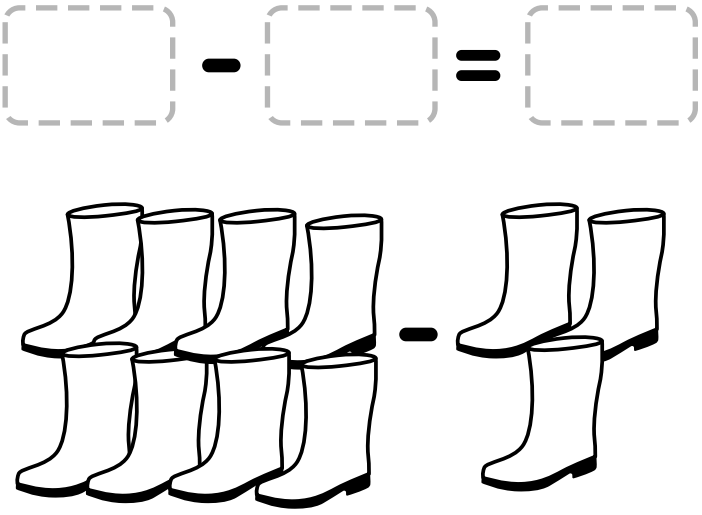

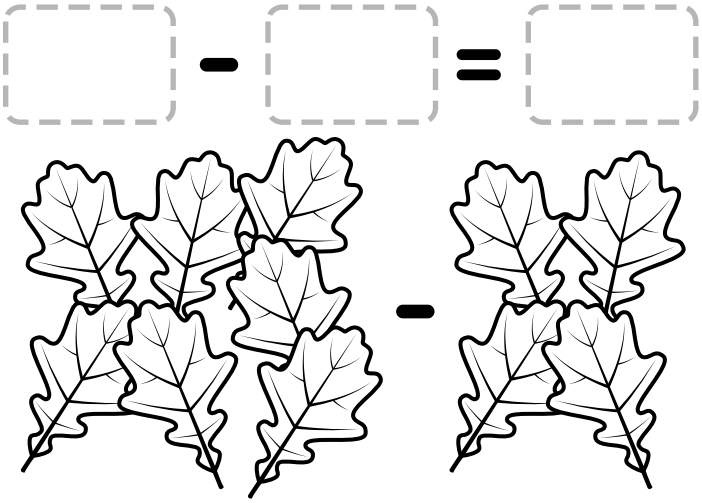

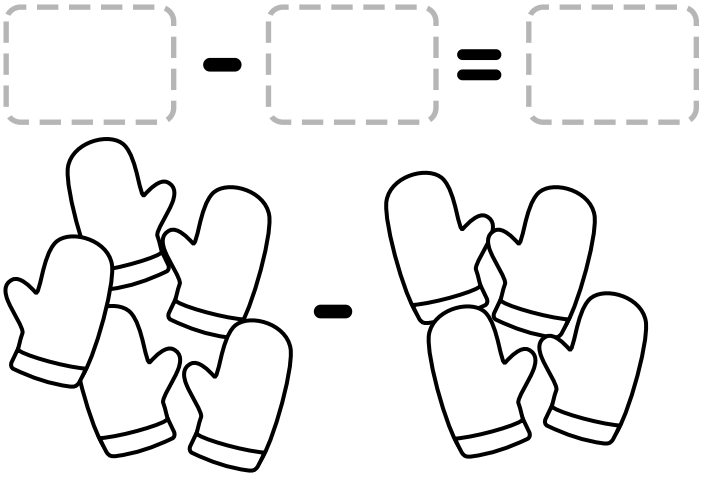

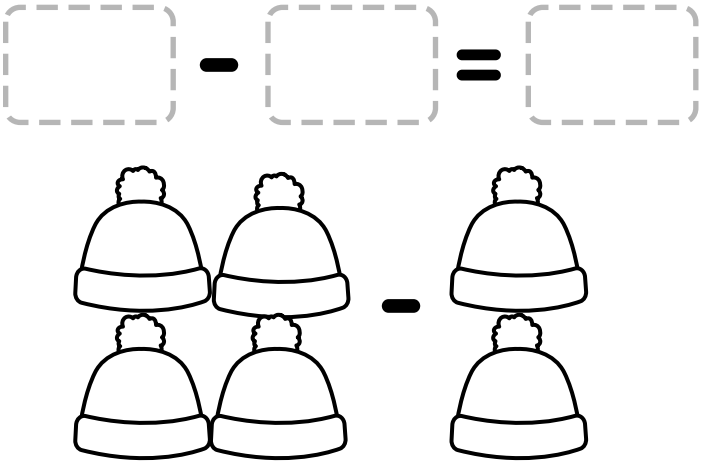

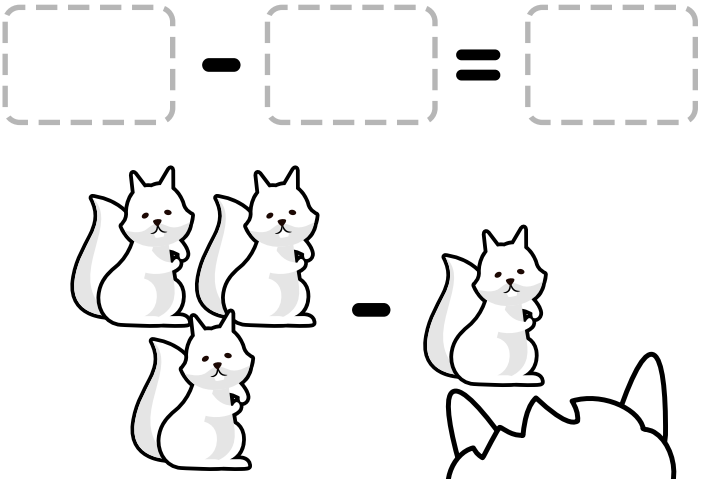

MOKYKIMĖS FIGŪRŲ! NUPIEŠK TOKIAS PAČIAS FIGŪRAS IR UŽPILDYK EILUTES.

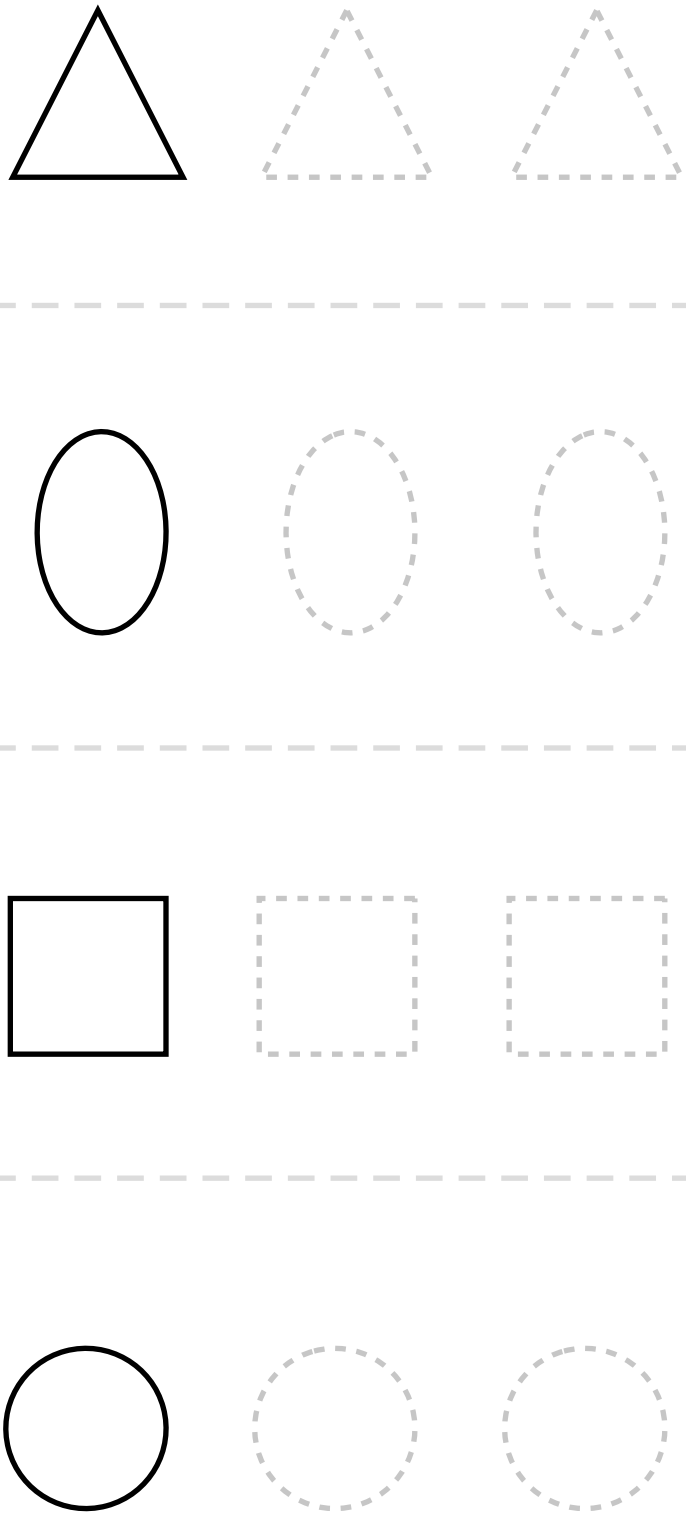

NUBRĖŽKITE APSKRITIMĄ APLINK TRŪKSTAMĄ DĖLIONĖS DALĮ. IŠKIRPK!

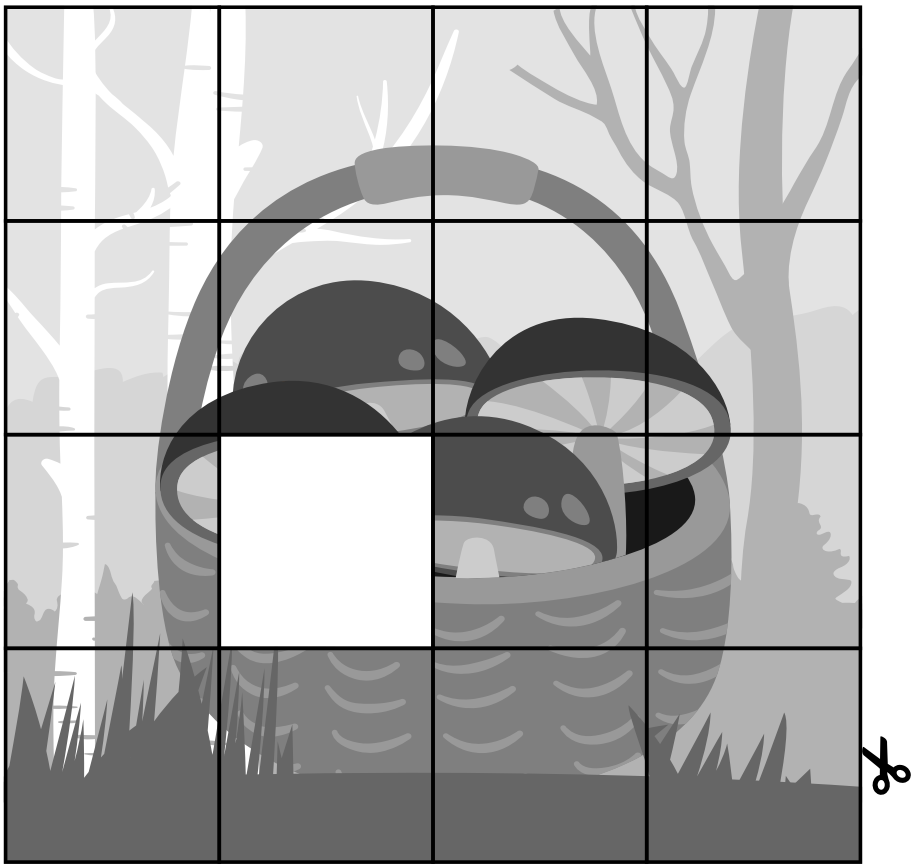

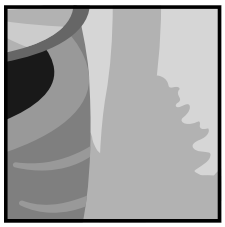

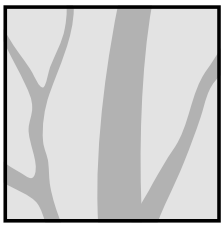

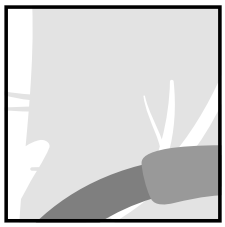

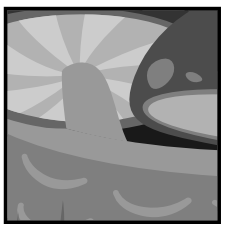

IŠSPRĘSK SUDOKU!

1			2
	3		4
3	2	4	
	1		

2	4		
	3		2
	2	3	1
		2	

		3	
	1	4	2
			4
		1	3

	1	4	2
		3	
4		1	

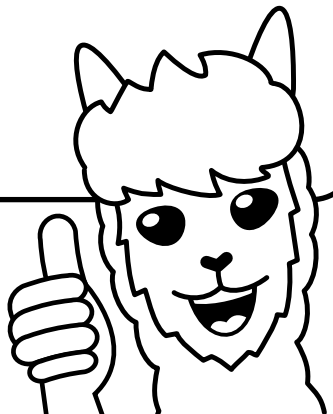

ALPA KIDS

Skaitmeniniai
edukaciniai žaidimai
lietuvių kalba

alpakids.com