SKRIV RÄTT SVAR PÅ ADDITIONERNA OCH BERÄKNA!

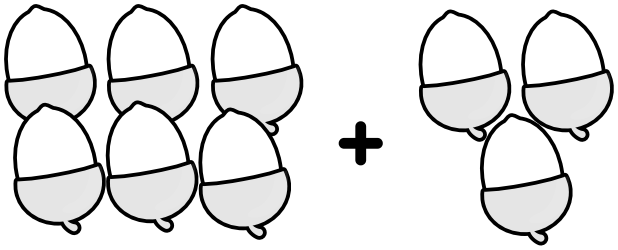

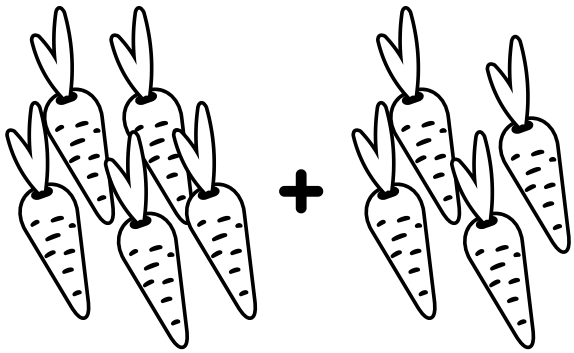

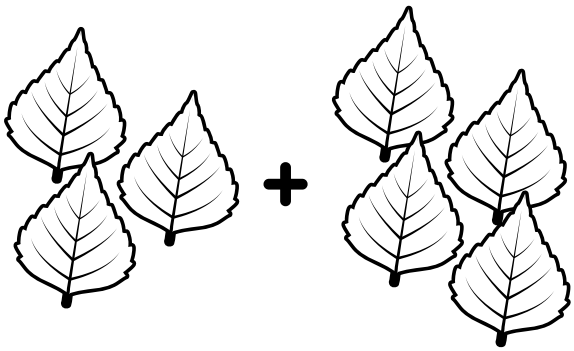

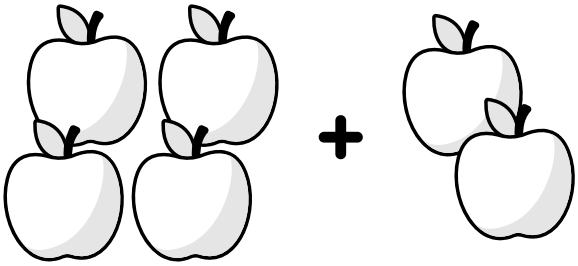

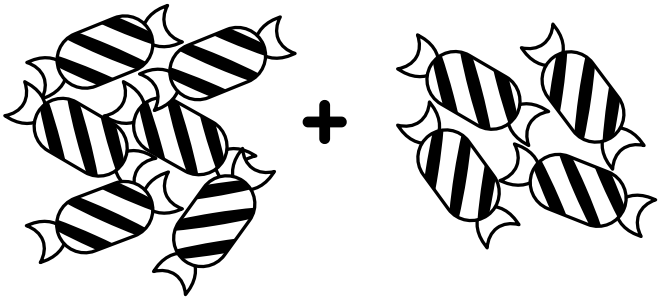

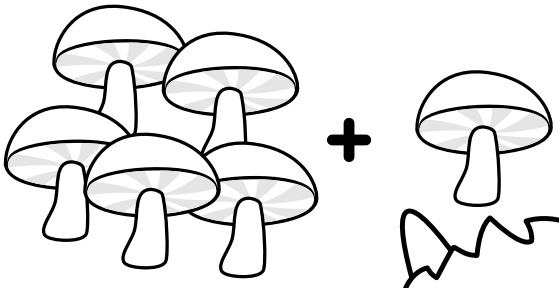

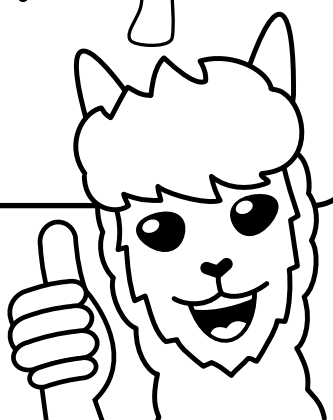

ALPA KIDS

Digitala kunskapsspel på svenska

alpakids.com

SKRIV RÄTT SVAR PÅ SUBTRAKTIONERNA OCH BERÄKNA!

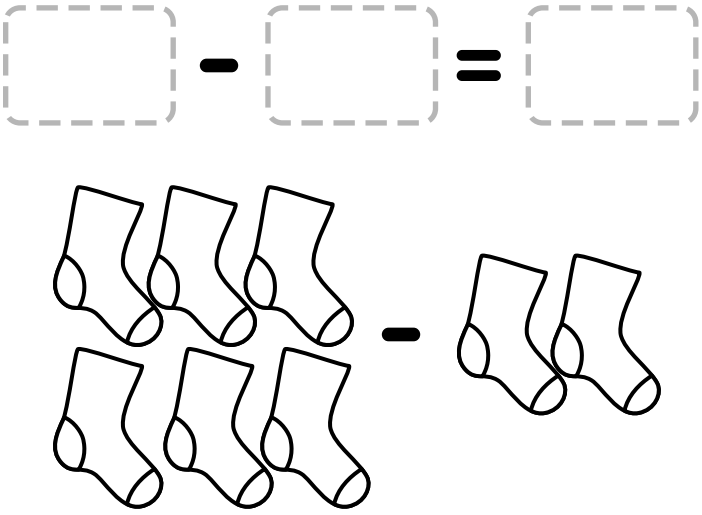

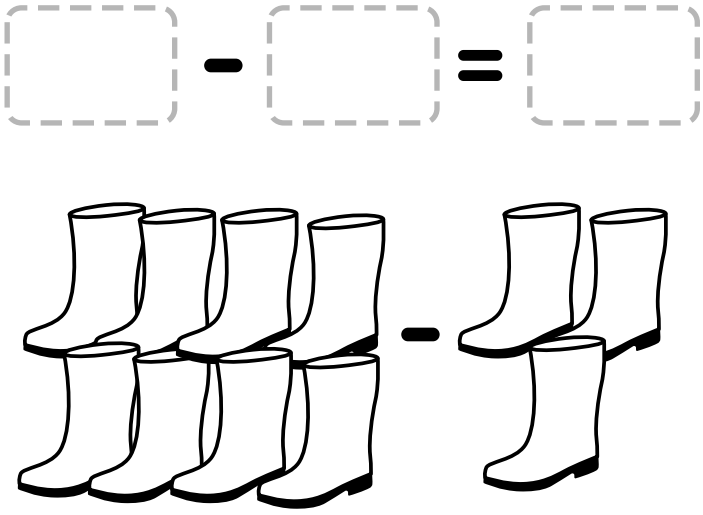

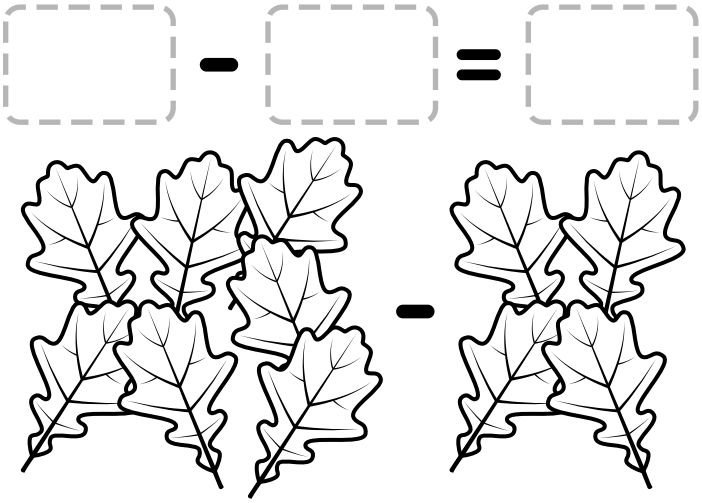

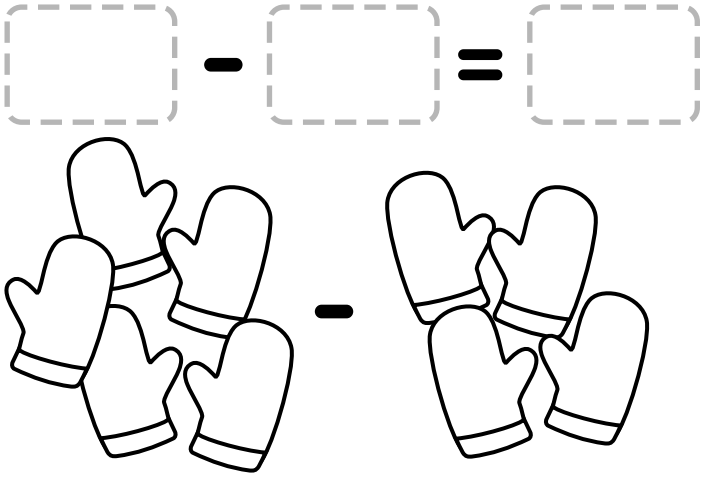

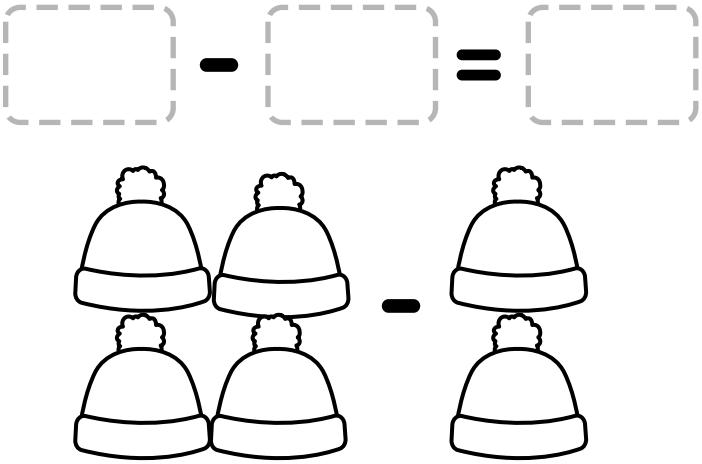

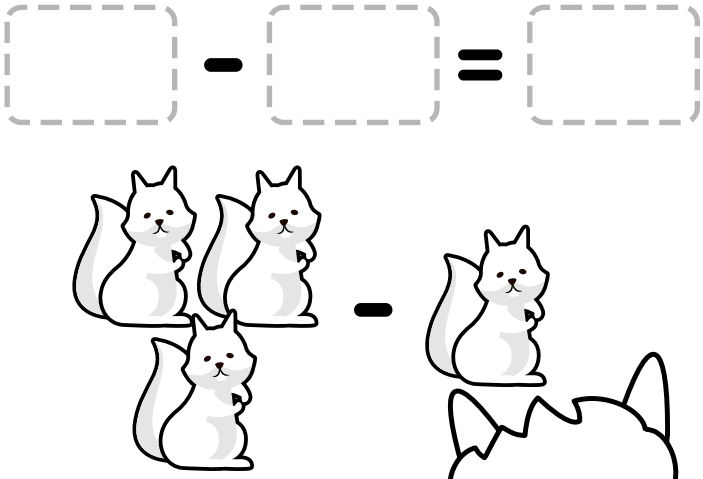

ALPA KIDS

Digitala kunskapsspel
på svenska

alpakids.com

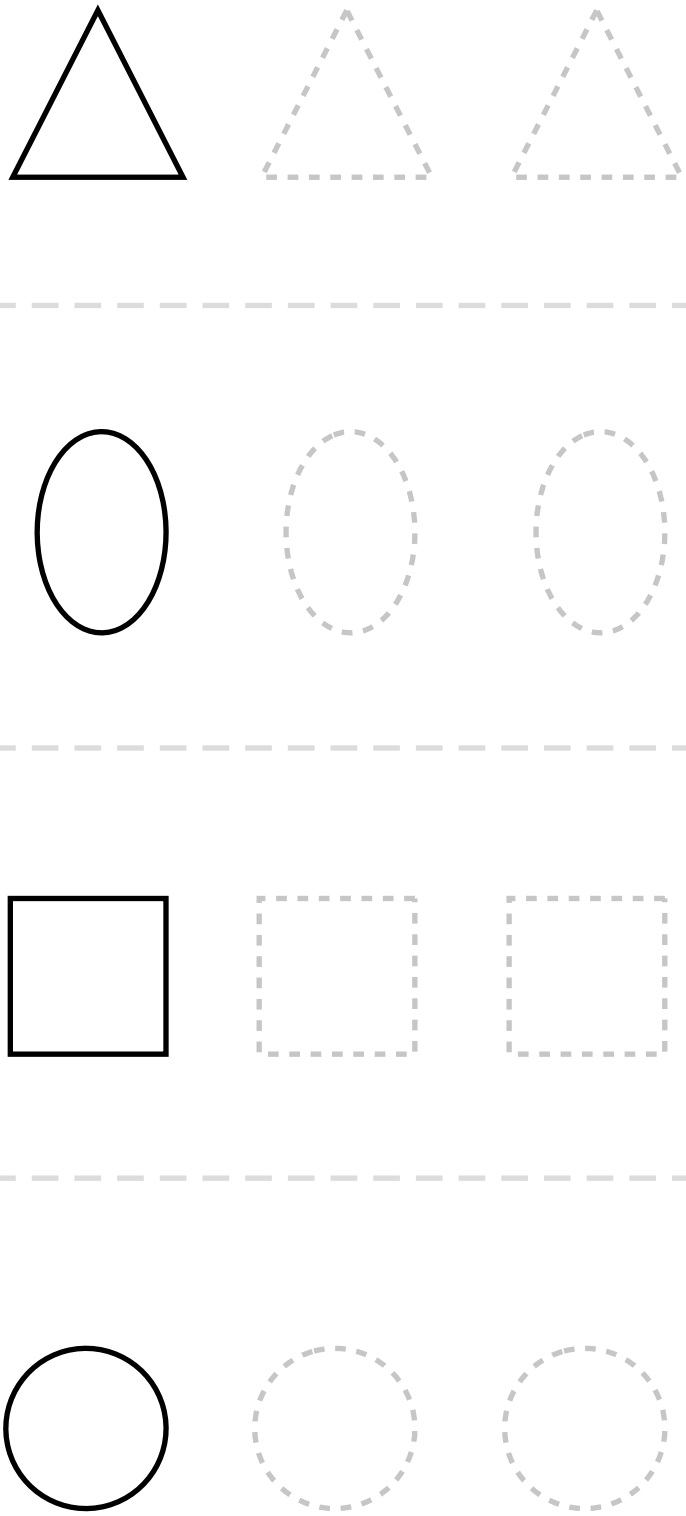

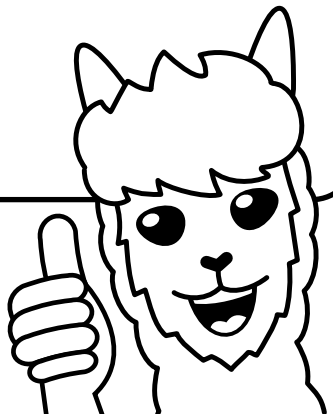

LÅT OSS LÄRA OSS FORMER! RITA SAMMA FORMER OCH GÖR FÄRDIGT RADERNA.

ALPA KIDS

Digitala kunskapsspel på svenska

alpakids.com

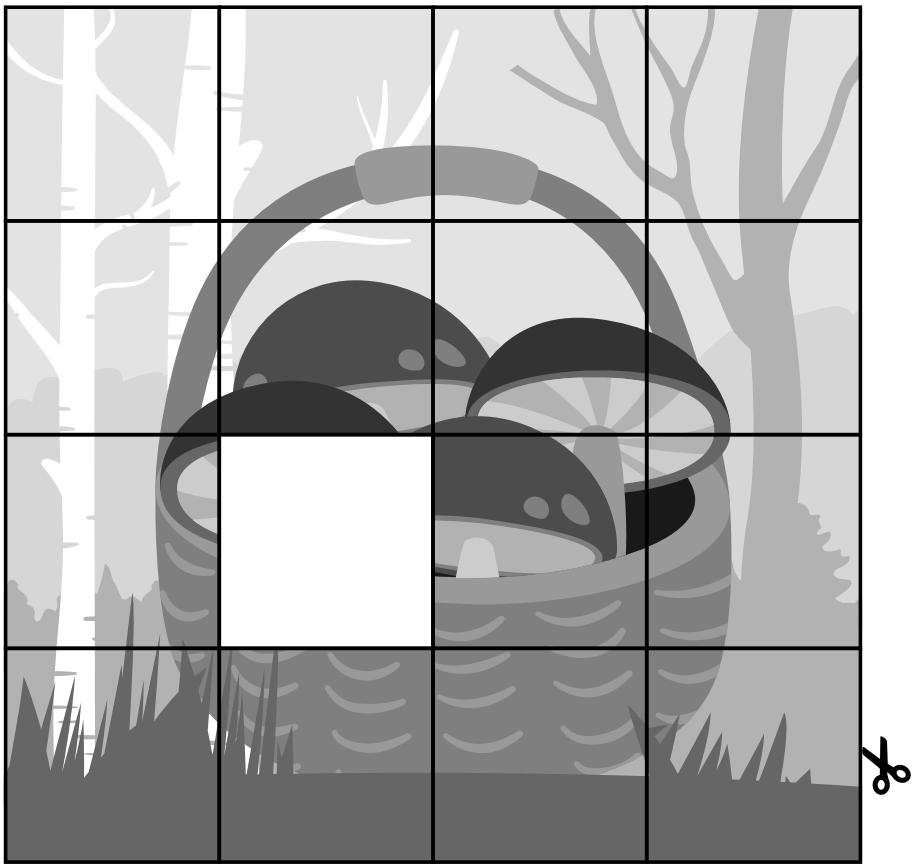

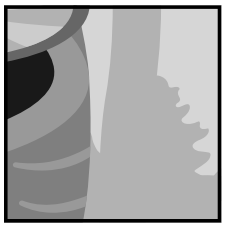

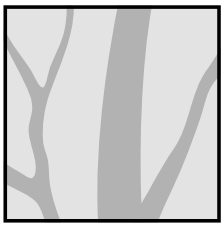

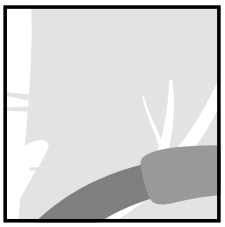

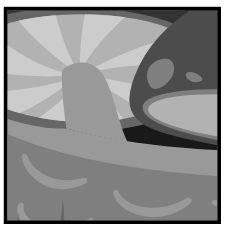

RITA EN CIRKEL RUNT DEN PUSSELBIT SOM SAKNAS. KLIPP!

ALPA KIDS

Digitala kunskapsspel
på svenska

alpakids.com

LÖS SUDOKUT!

1			2
	3		4
3	2	4	
	1		

2	4		
	3		2
	2	3	1
		2	

		3	
	1	4	2
			4
		1	3

	1	4	2
		3	
4		1	

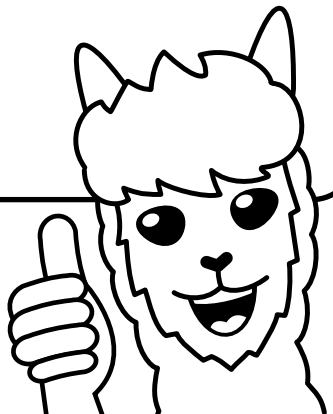

ALPA KIDS

Digitala kunskapsspel
på svenska

alpakids.com