НАПИШИ ПРАВИЛЬНІ ДІЇ ДОДАВАННЯ ТА ОБЧИСЛИ ЇХ!

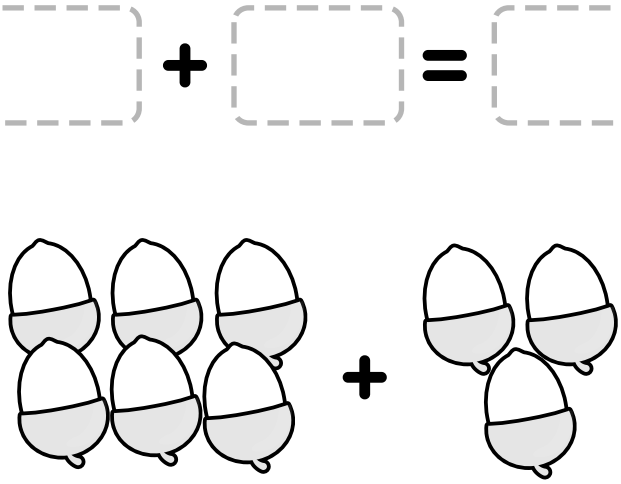

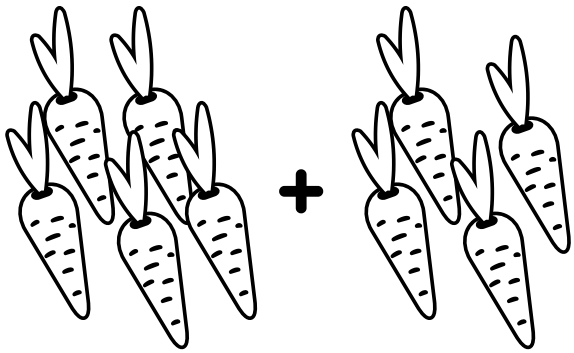

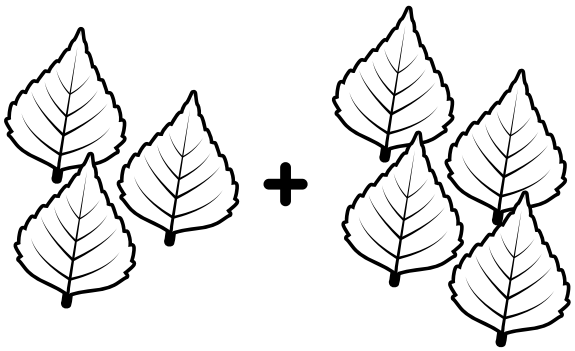

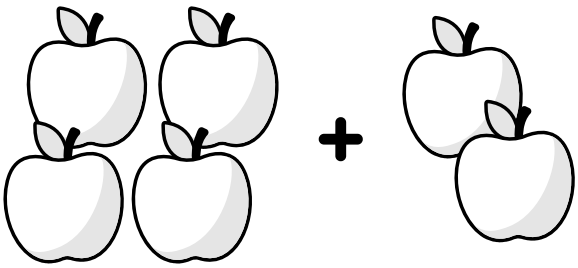

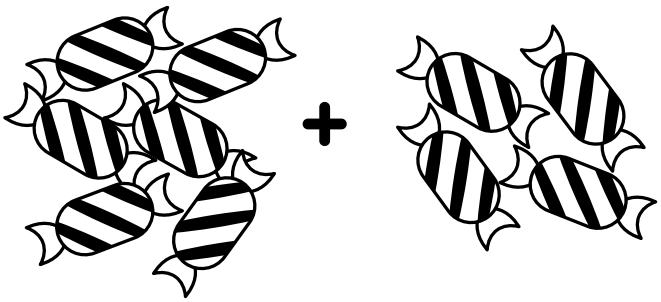

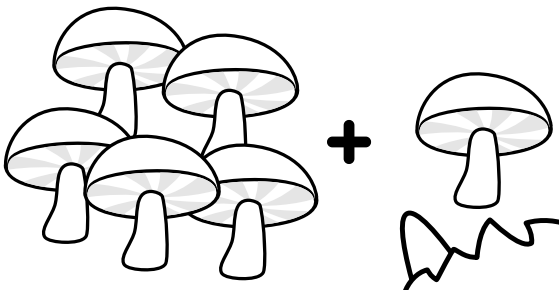

ALPA KIDS

Цифрові навчальні ігри українською мовою

alpakids.com

НАПИШИ ПРАВИЛЬНІ ДІЇ ВІДНІМАННЯ ТА ОБЧИСЛИ ЇХ!

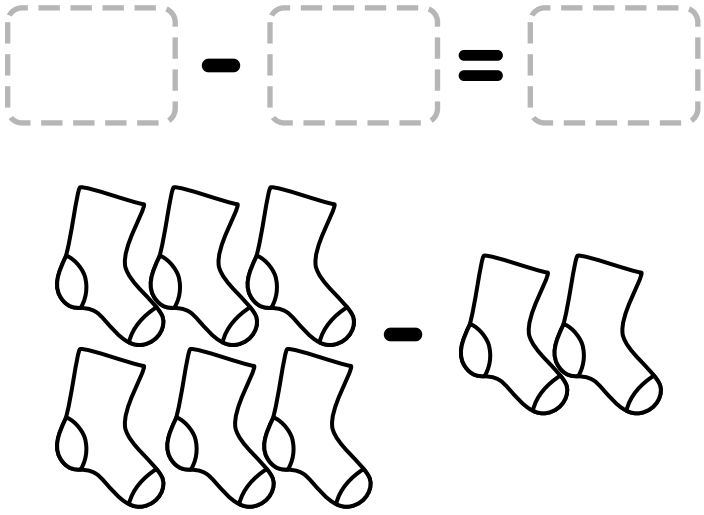

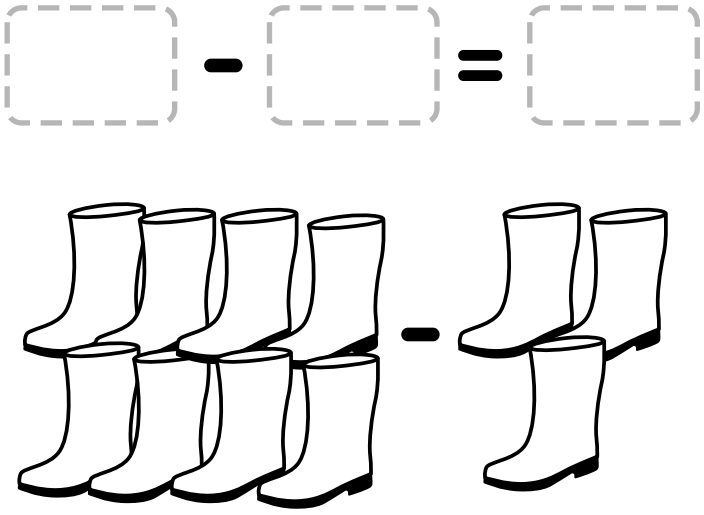

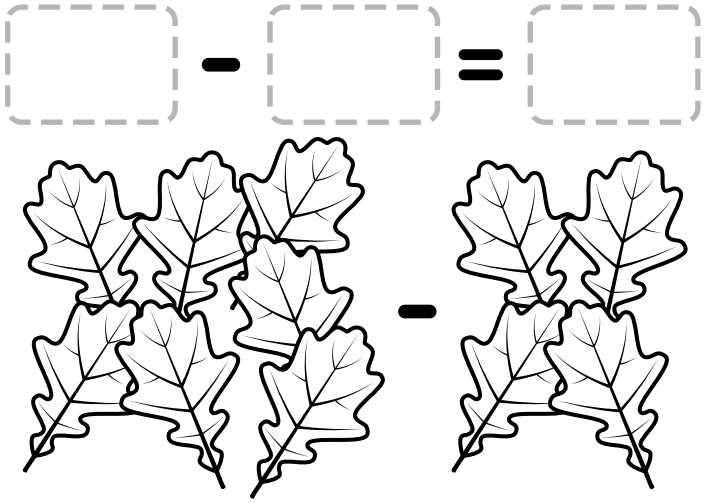

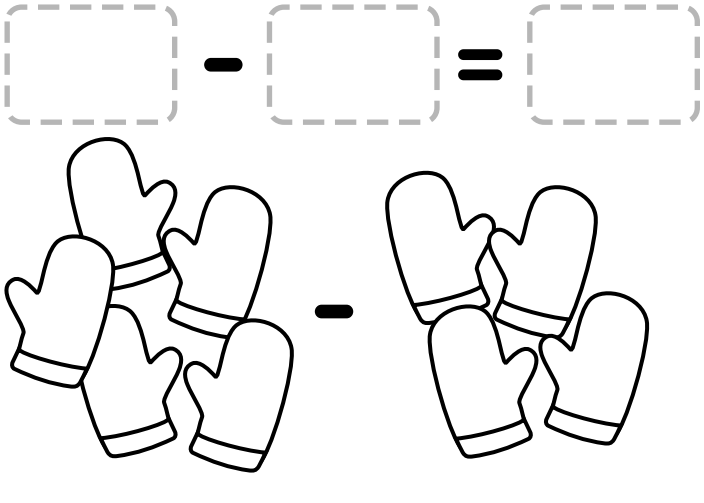

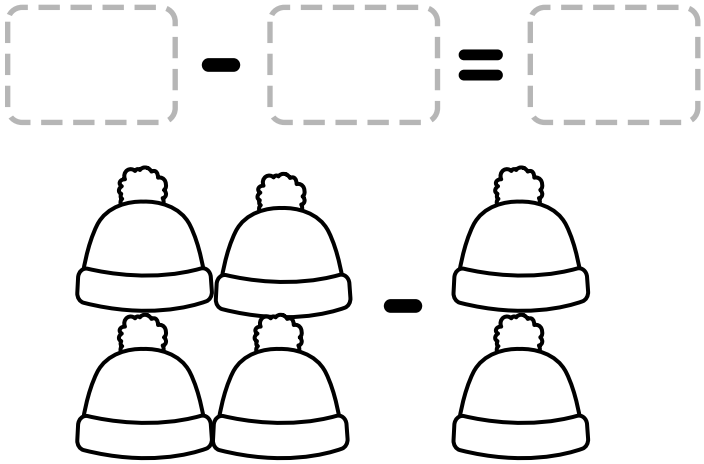

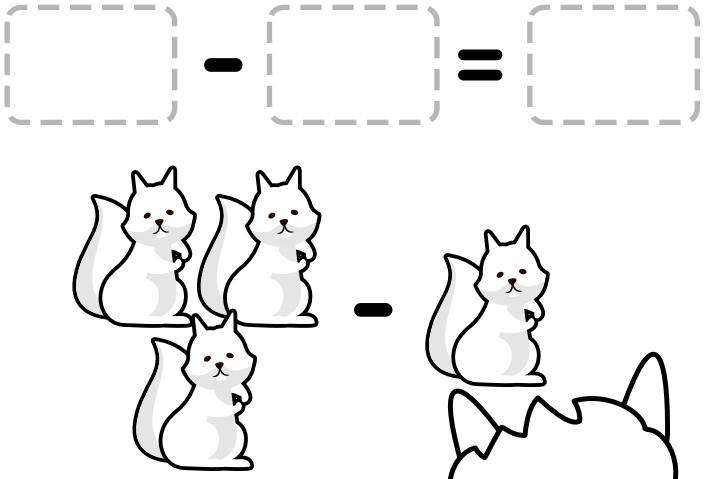

ALPA KIDS

Цифрові навчальні ігри українською мовою

alpakids.com

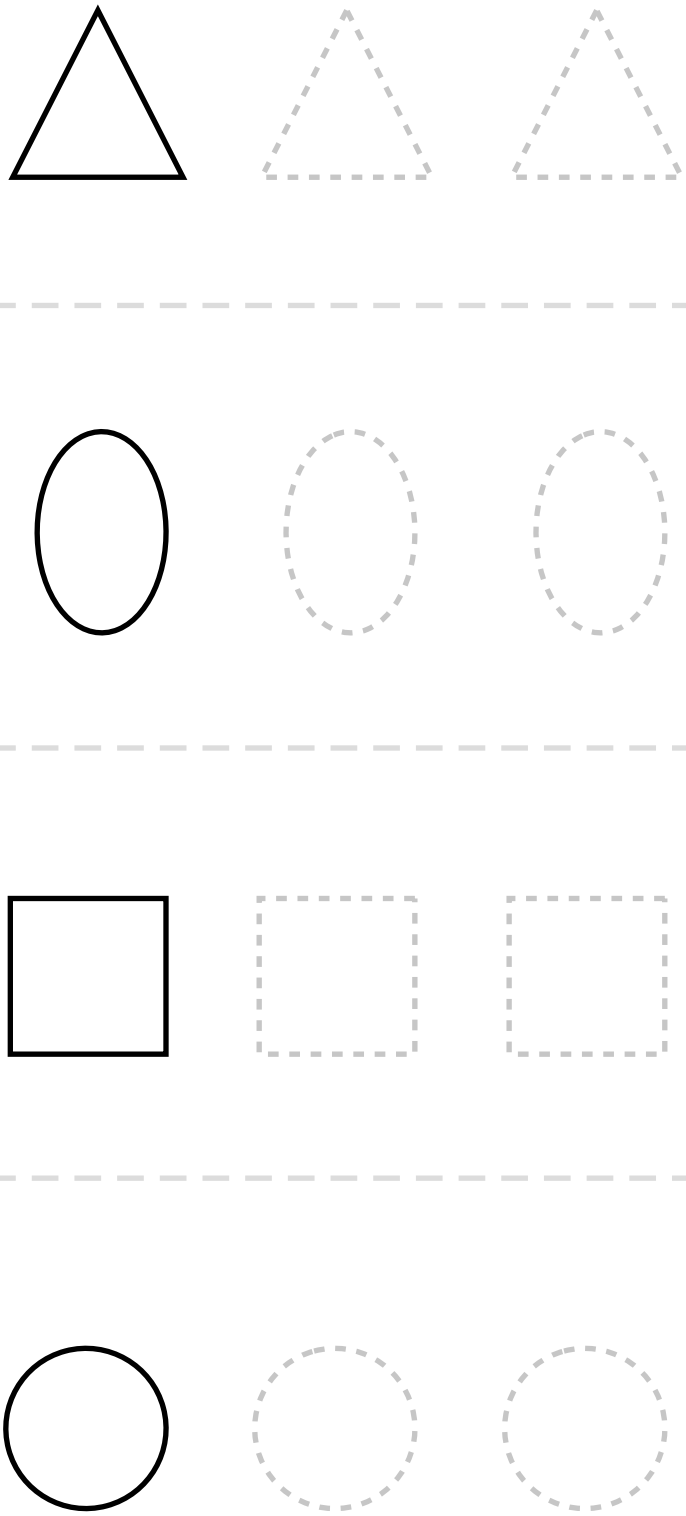

ДАВАЙ ВИВЧИМО ФІГУРИ! НАМАЛЮЙ ОДНАКОВІ ФІГУРИ ТА ЗАВЕРШИ РЯДИ.

ALPA KIDS

Цифрові навчальні ігри українською мовою

alpakids.com

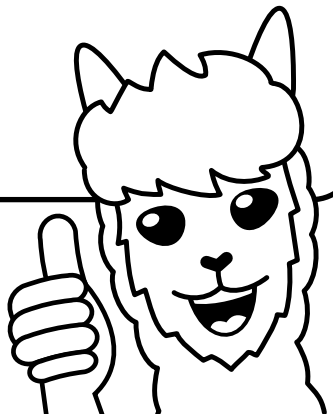

ОБВЕДИ ВІДСУТНЮ ЧАСТИНУ ПАЗЛА. ВИРІЖ!

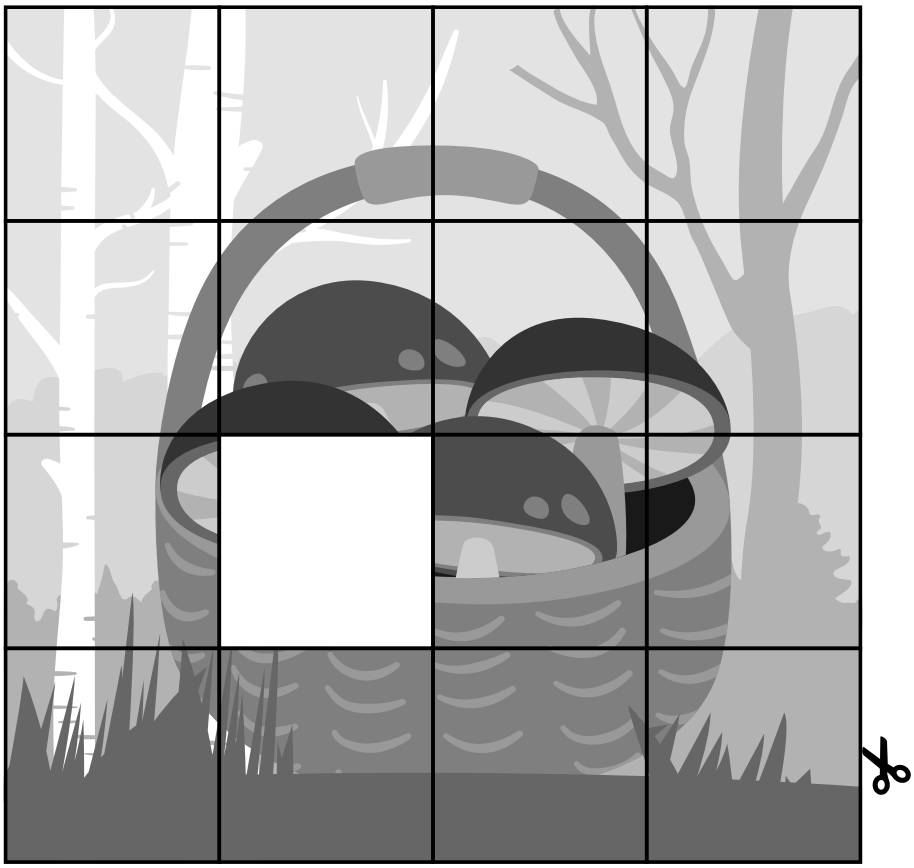

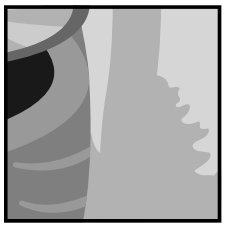

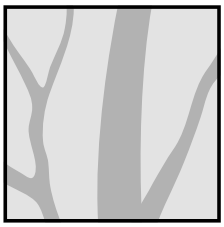

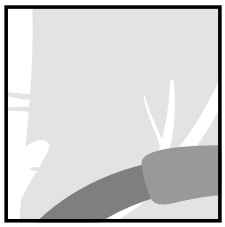

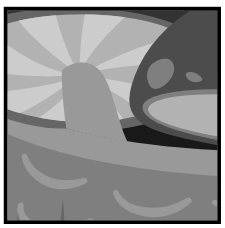

ALPA KIDS

Цифрові навчальні ігри українською мовою

alpakids.com

РОЗВ'ЯЖИ СУДОКУ!

1			2
	3		4
3	2	4	
	1		

2	4		
	3		2
	2	3	1
		2	

		3	
	1	4	2
			4
		1	3

	1	4	2
		3	
4		1	

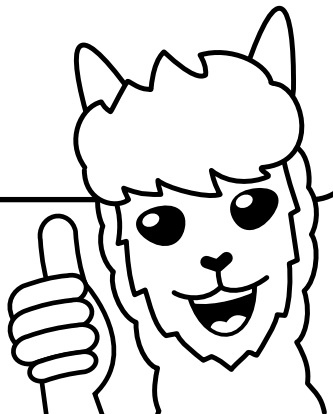

ALPA KIDS

Цифрові навчальні ігри українською мовою

alpakids.com