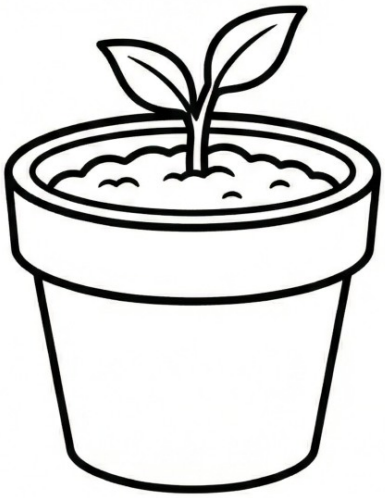

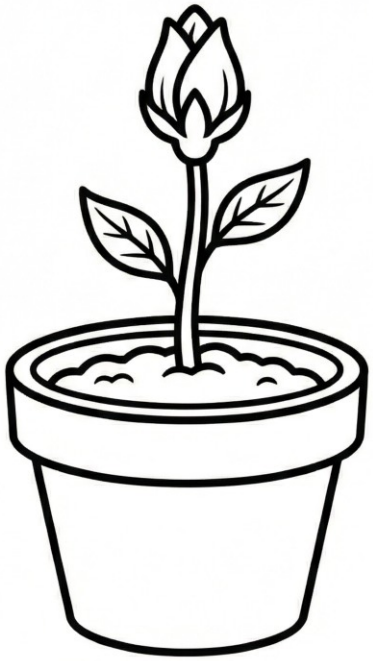

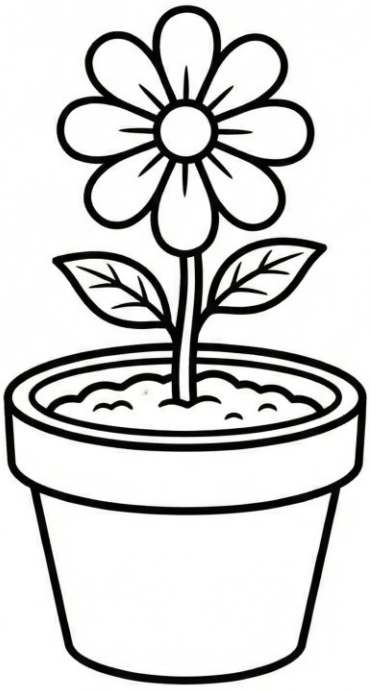

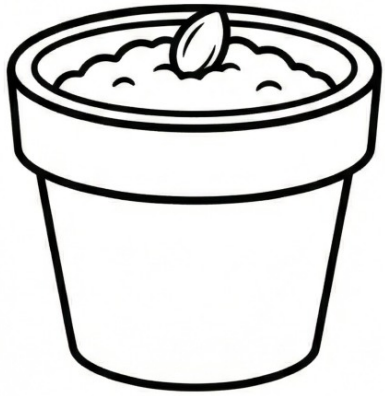

KUIDAS LILL KASVAB? PANE PILDID ÕIGESSE JÄRJEKORDA, KIRJUTADES NUMBRID 1–4.

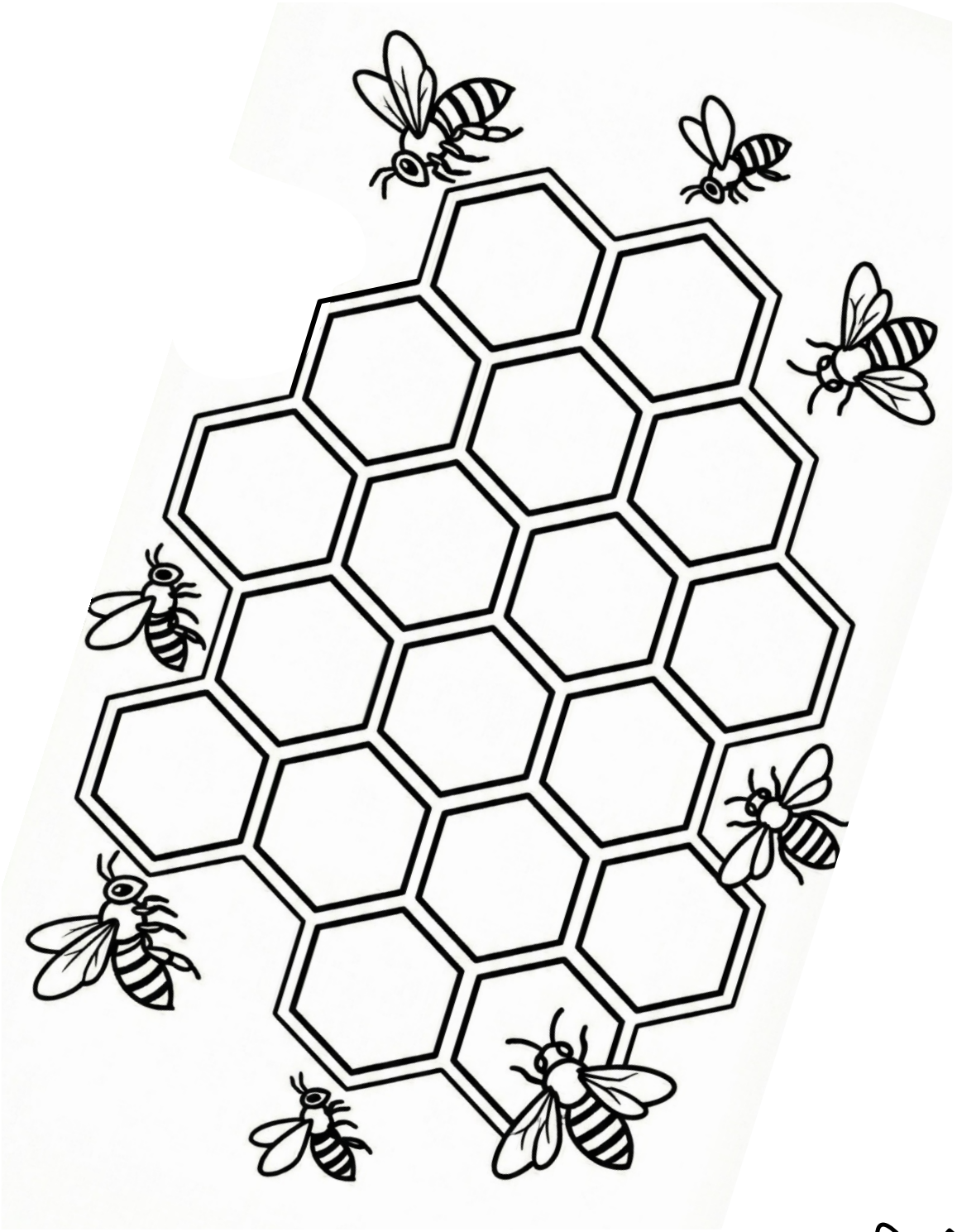

MESILASED ON OSAVAD MATEMAATIKUD! LOENDA KOKKU KÄRJEKANNUD. KUI SA VÄRVID NEIST 7 KOLLASEKS, SIIS KUI PALJU JÄÄB VALGEKS? VASTUS:

KUI PALJU KUJUNDEID ON:

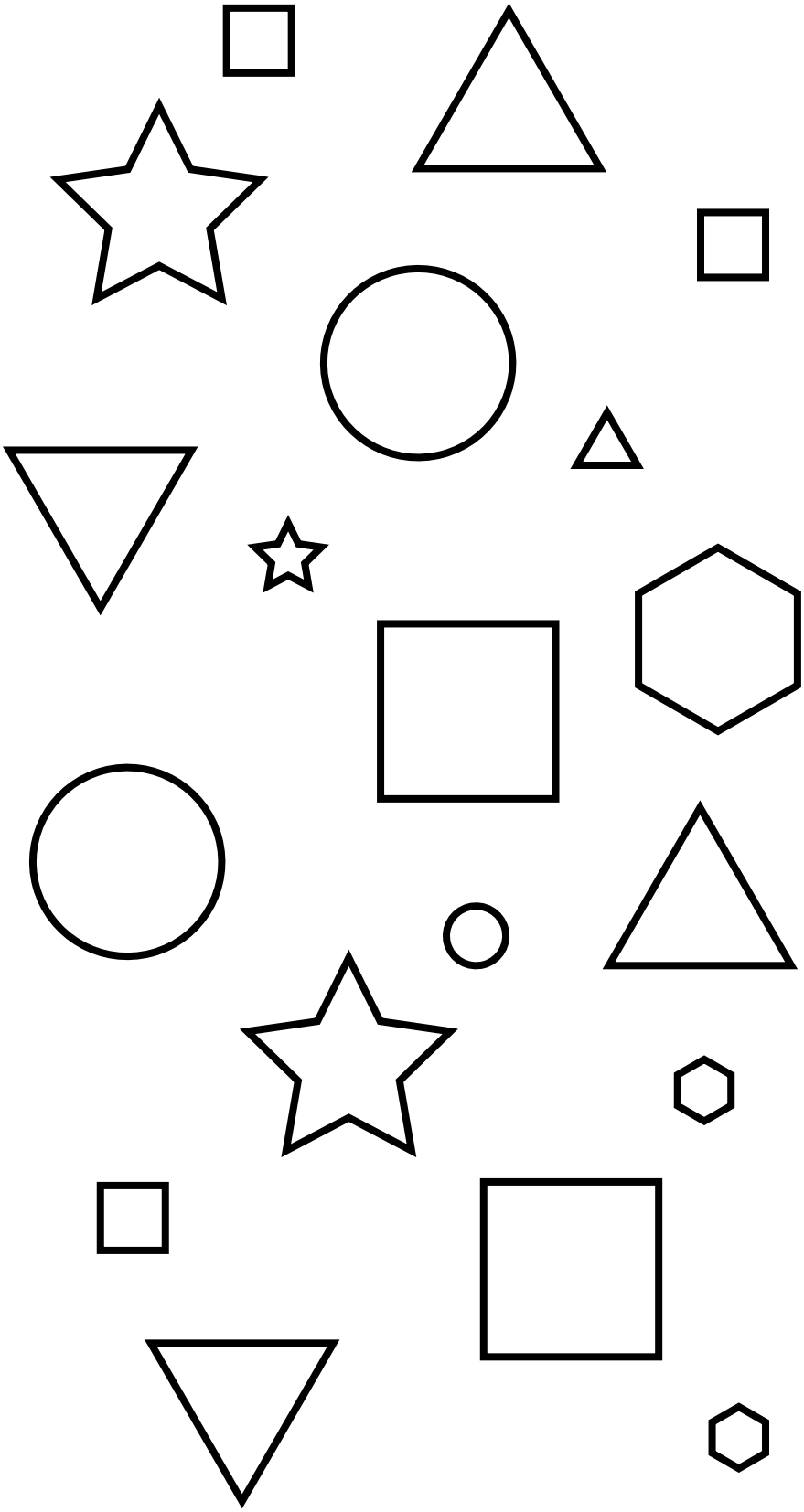

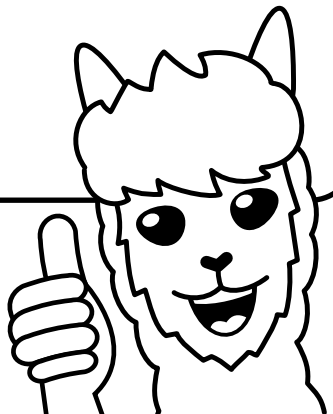

NELINURKSEID?

KOLMNURKSEID?

ÜMMARGUSI?

VÄIKSEID?

MESILASED ON VÄGA USINAD! TÕMBA RING ÜMBER ASJADELE, MIDA MESILANE VAJAB ELAMISEKS JA MEE TEGEMISEKS.

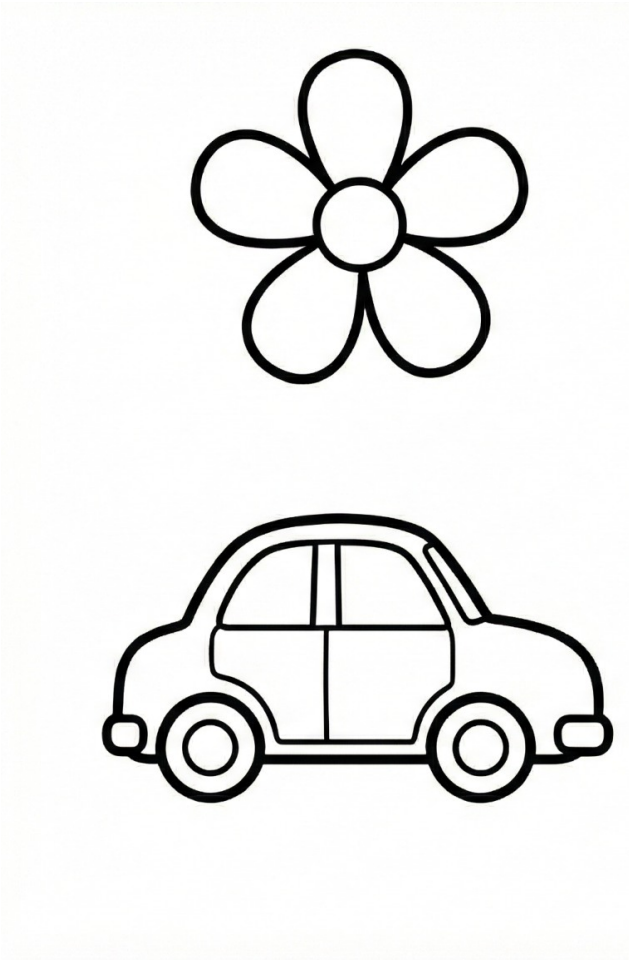

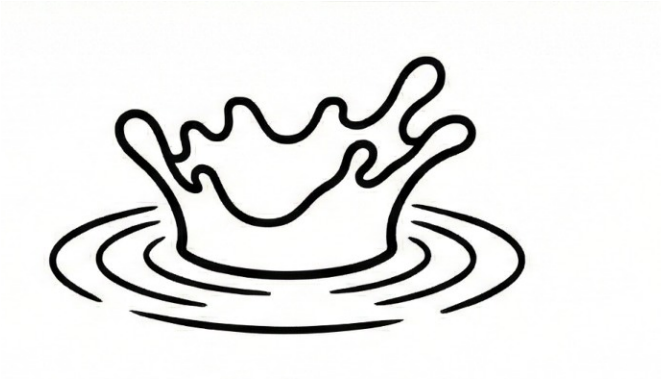

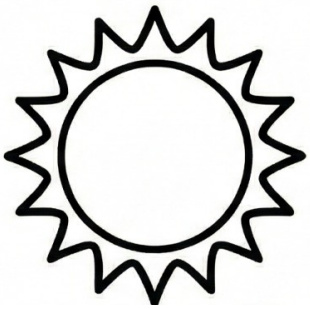

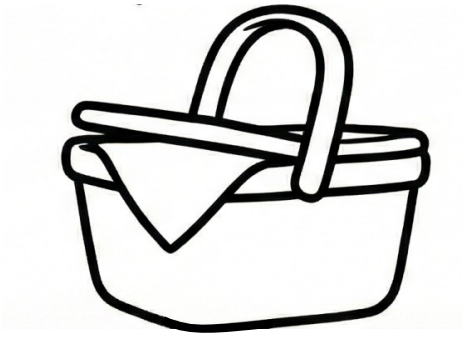

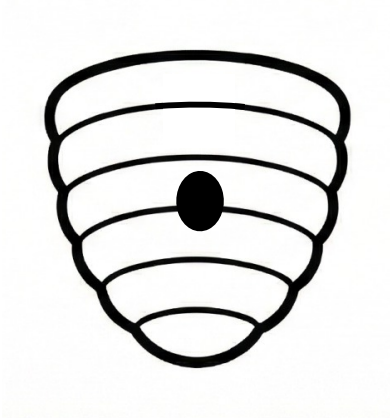

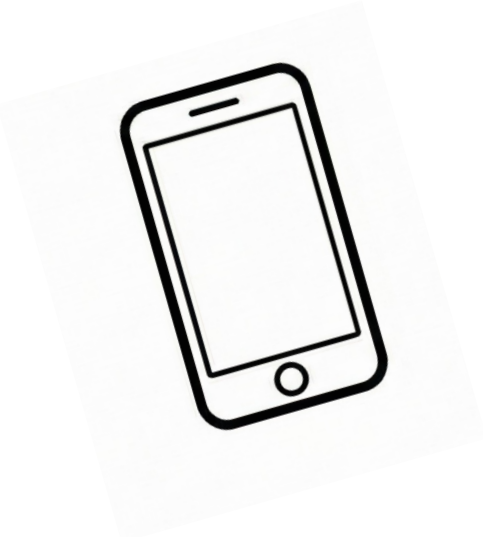

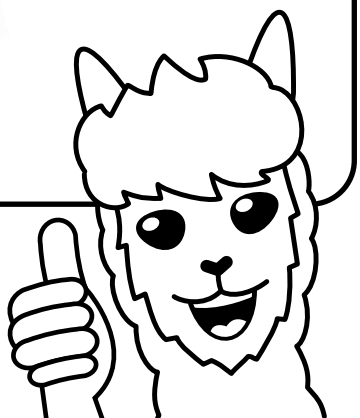

KES ELAVAD SINU KODUS? JOONISTA KÕIK OMA PERELIIKMED.

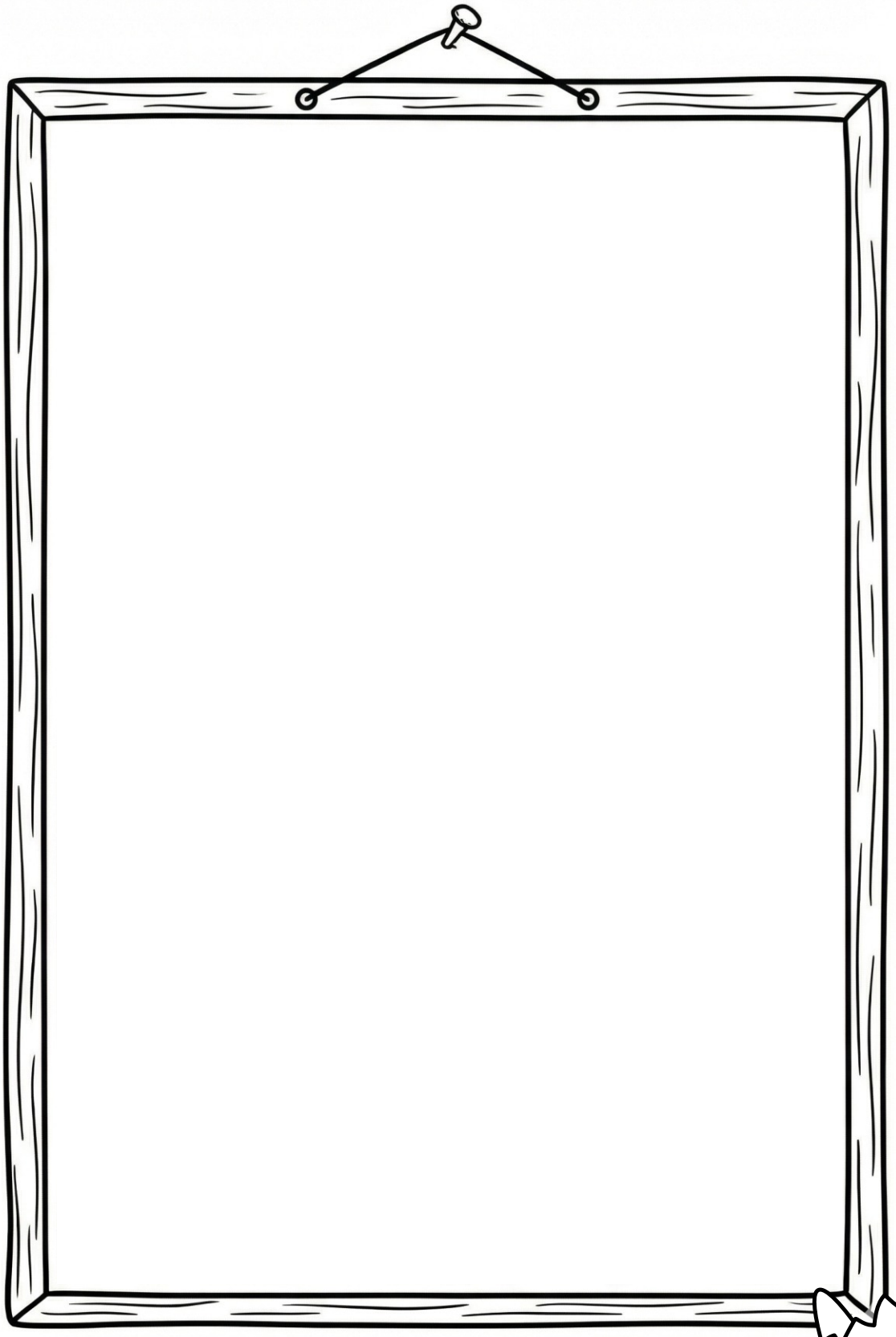

ALPA KIDS

Eestikeelsed digiõppemängud

www.alpa.ee

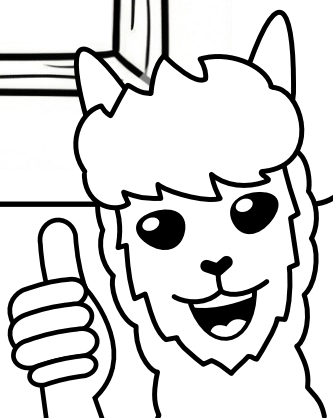